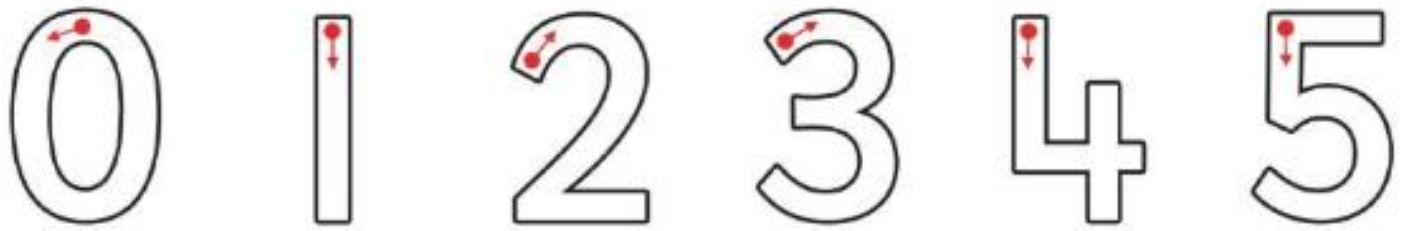

Practise your number formation.

Maths

YR R

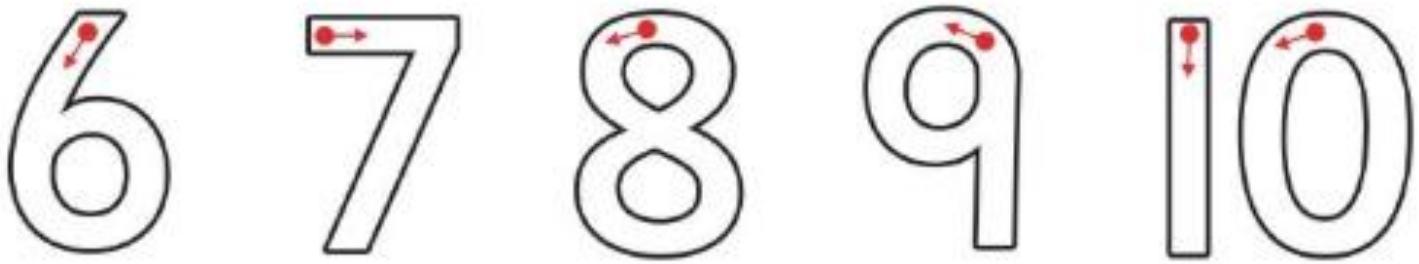

Monday

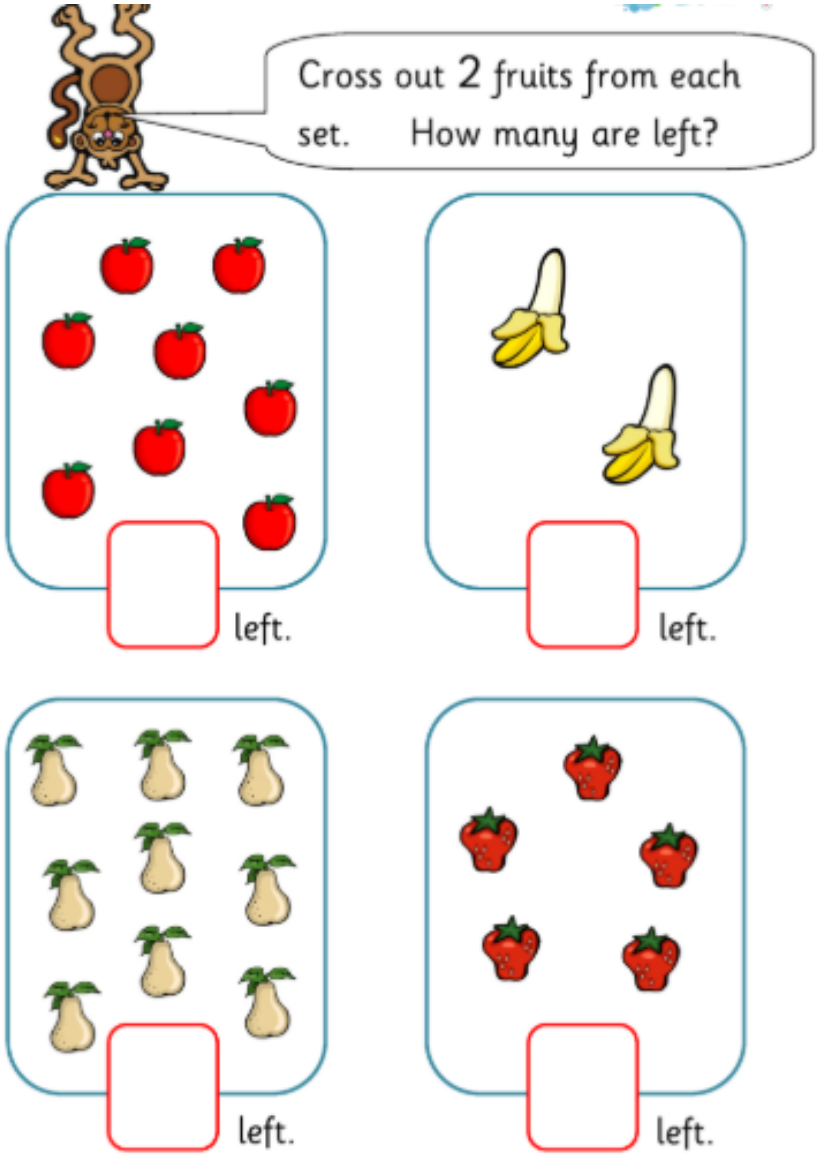

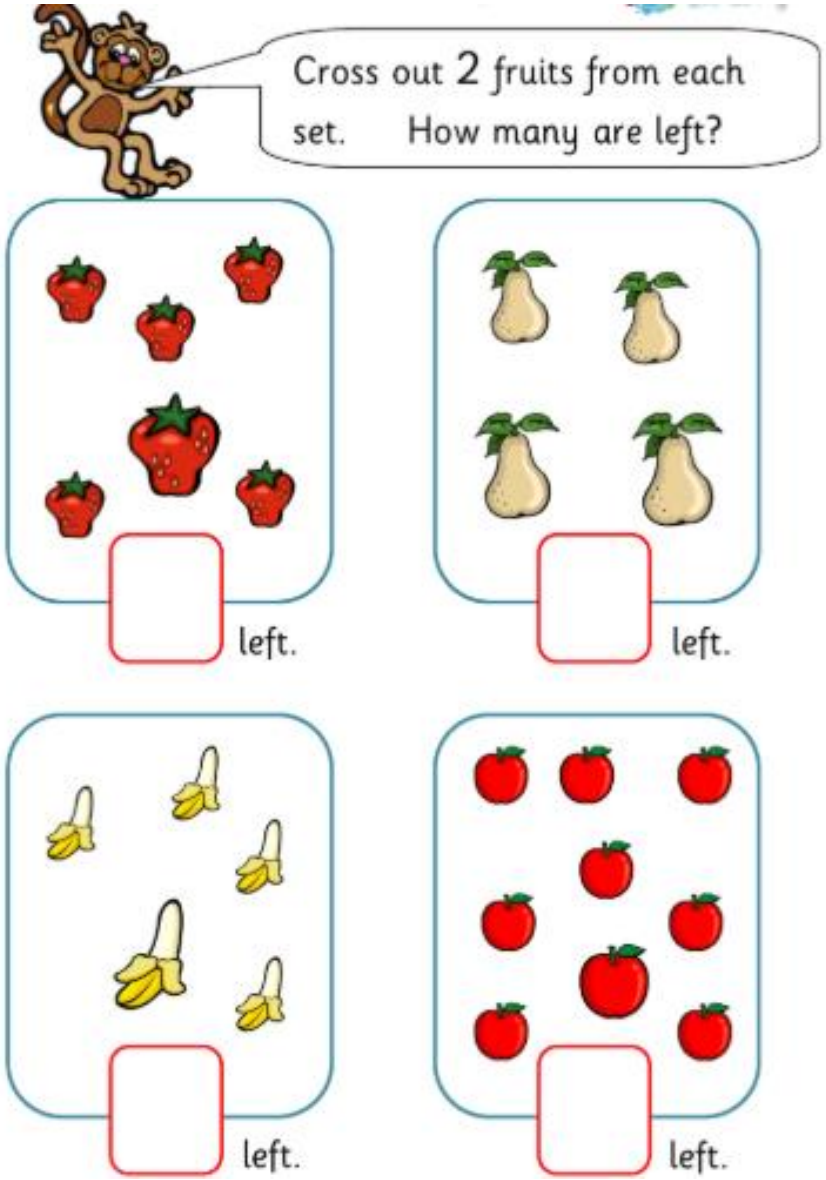

Try writing some of the questions as a sum. The sum for the 1st question would be 8 – 2 = 6

Tuesday

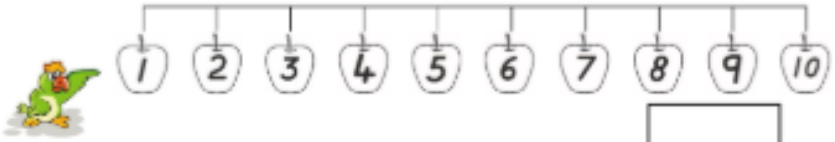

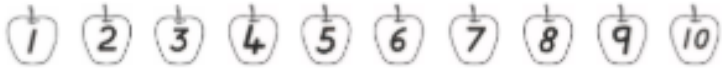

Use the number line to help you add these numbers:

2 and 3 ☐

4 and 1 ☐

3 and 5 ☐

1 and 3 ☐

2 and 2 ☐

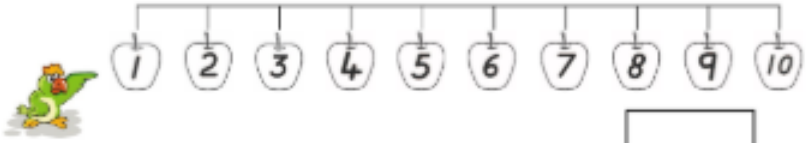

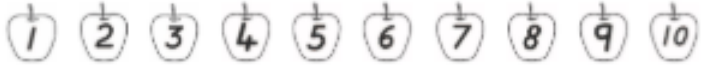

Use the number line to help you add these numbers:

5 and 2 ☐

2 and 4 ☐

1 and 5 ☐

4 and 5 ☐

3 and 3 ☐

Wednesday

Remember to put a mark on each one when you have counted it. You don't want to count the same one twice!

Draw a line joining each set with the matching number.

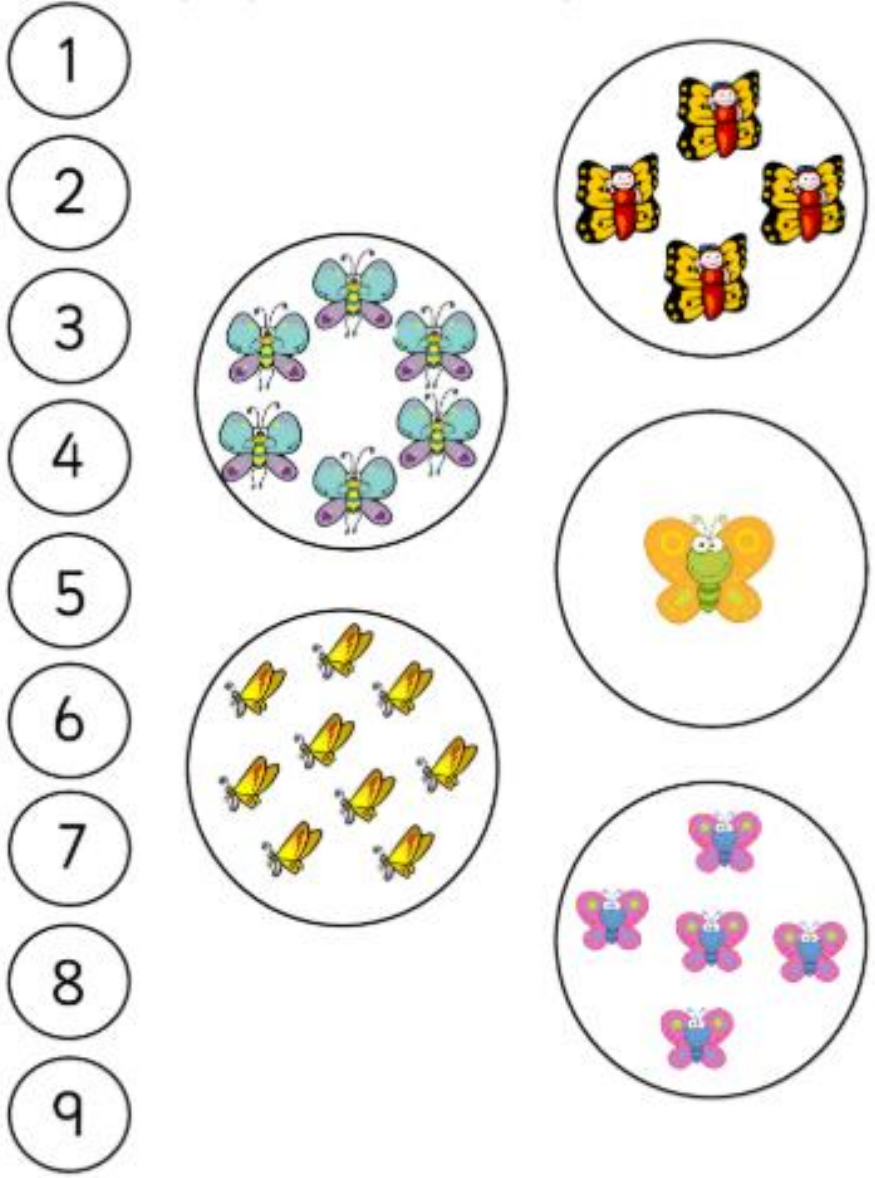

Draw a line joining each set with the matching number.

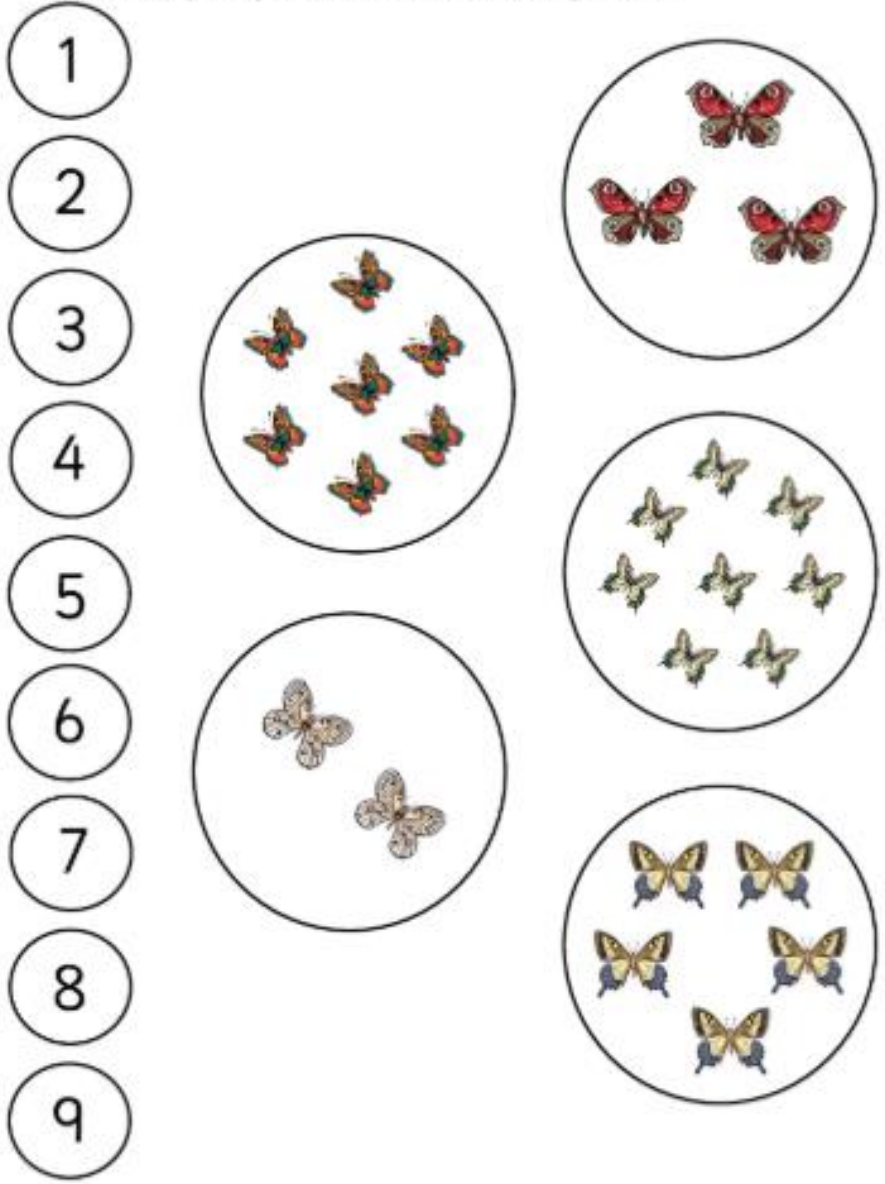

Thursday

1.

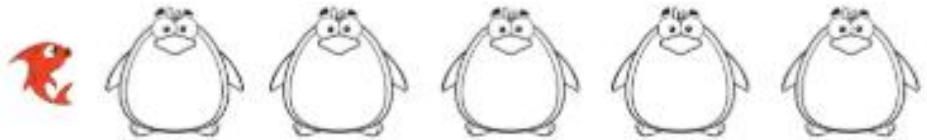

Colour the second penguin from the fish.

2.

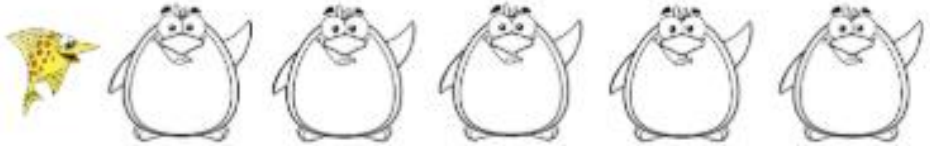

Colour the third penguin from the fish.

3.

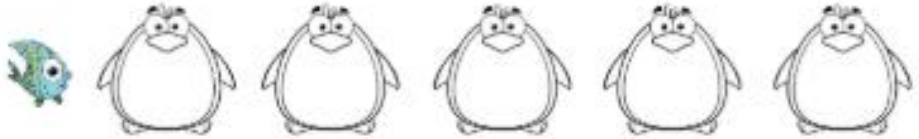

Colour the first penguin from the fish.

4.

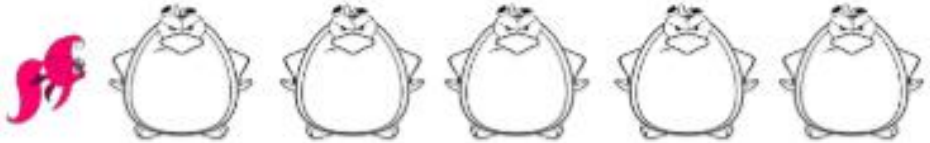

Colour the fourth penguin from the fish.

1.

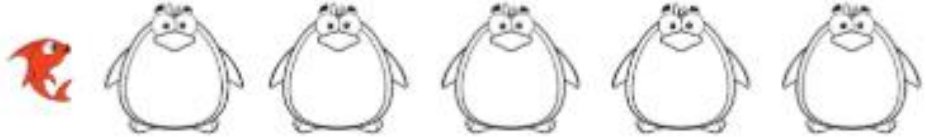

Colour the fourth penguin from the fish.

2.

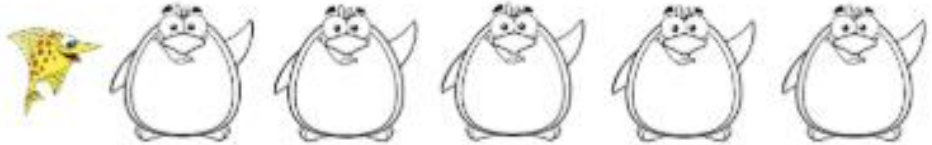

Colour the fifth penguin from the fish.

3.

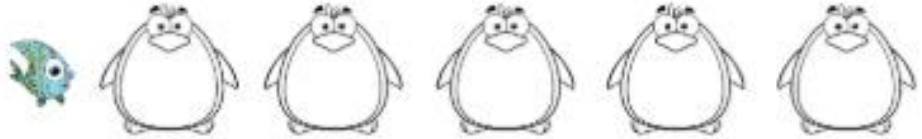

Colour the third penguin from the fish.

4.

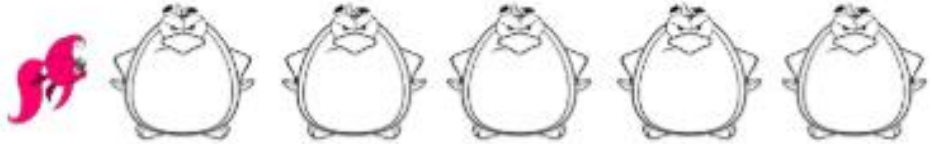

Colour the second penguin from the fish.

Friday

Number lines 0-20

Maths worksheets from urbrainy.com

1. Fill in the gaps in the number line.

0	1	2		4	5	6		8	9	10	11		13	14	15	16	17	18		20

2. Fill in the gaps in the number line.

0	1	2	3	4		6	7	8		10	11	12	13		15	16		18	19	20

https://www.youtube.com/watch?v=u0POHoFxyjU

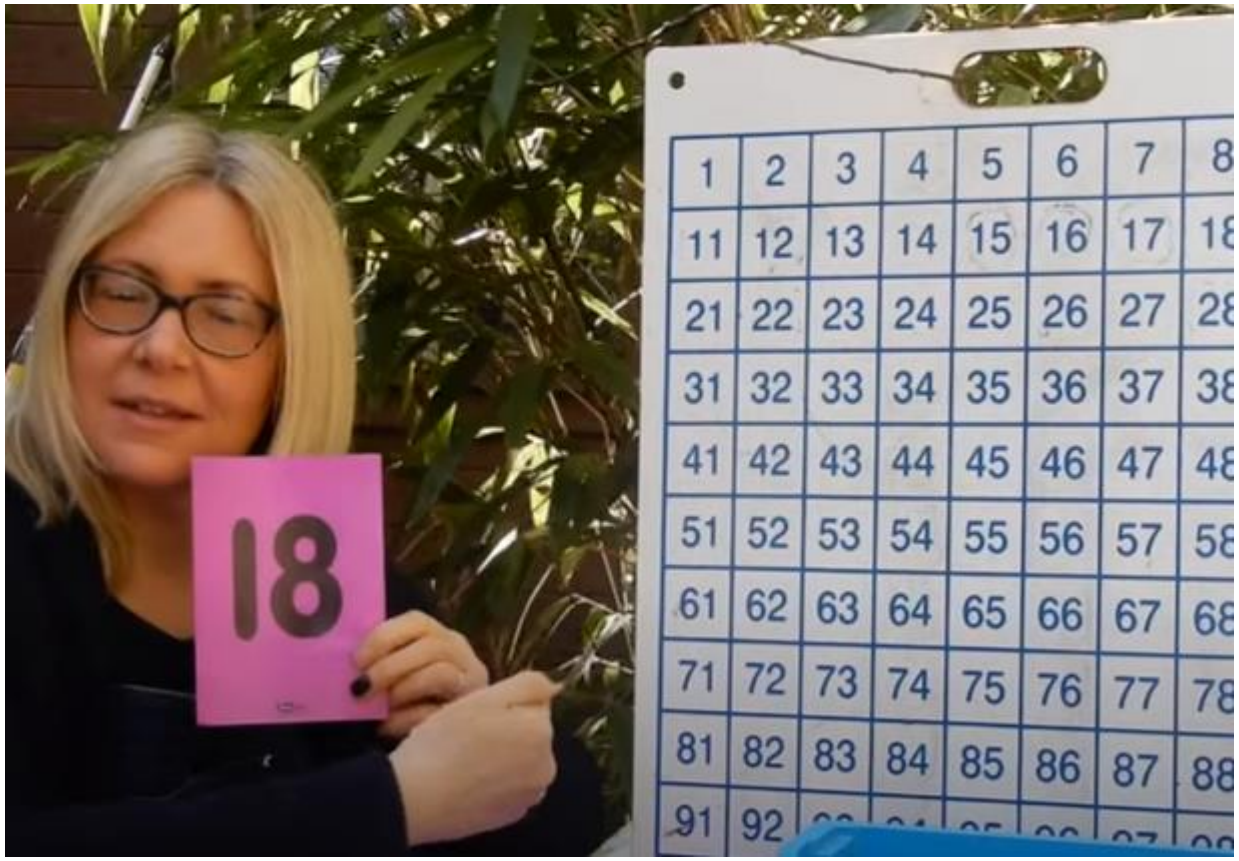

Here are some maths number lessons on YouTube, again there are lots of them. See what you think?